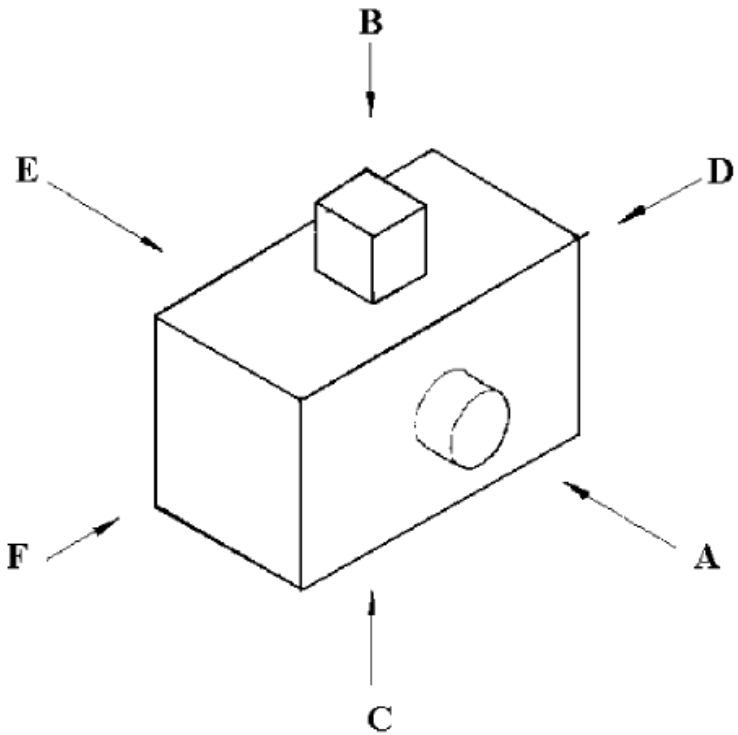

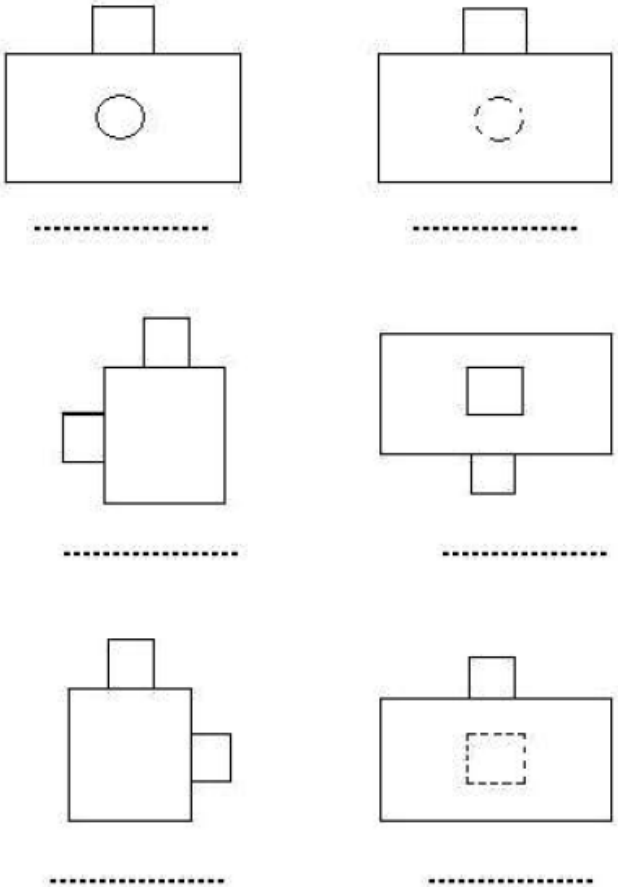

EXERCISES. In which direction must the object be viewed to produce the views shown opposite, taking 'A' as the FRONT VIEW. Put the appropriate letter under the view.

DRG.	ORTHOGRAPHIC PROJECTION	EXERCISE 1

EXERCISES. Study the two drawings and complete the table by matching the numbered surfaces of the orthogonal drawing with the lettered surfaces of the isometric drawing.

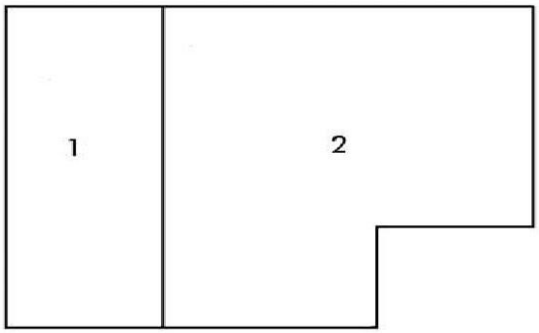

TOP VIEW

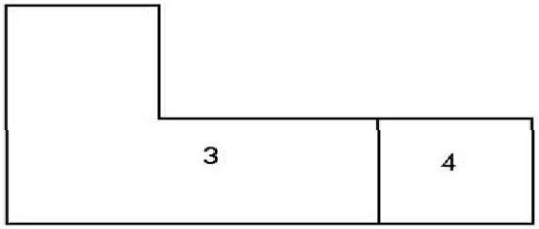

FRONT VIEW

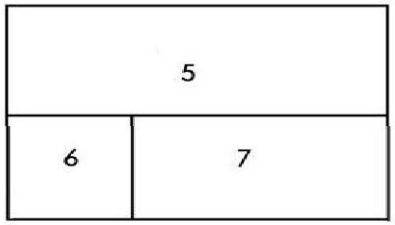

SIDE VIEW

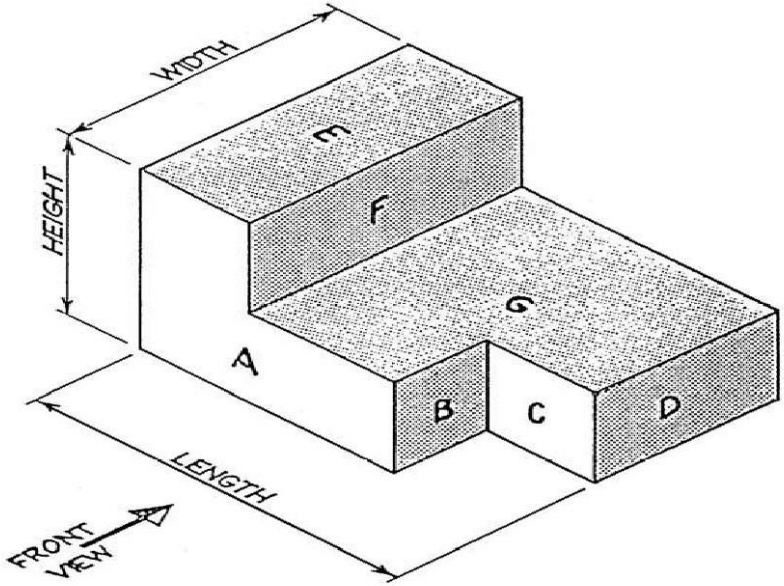

A	B	C	D	E	F	G

DRG.	ORTHOGRAPHIC PROJECTION	EXERCISE 2

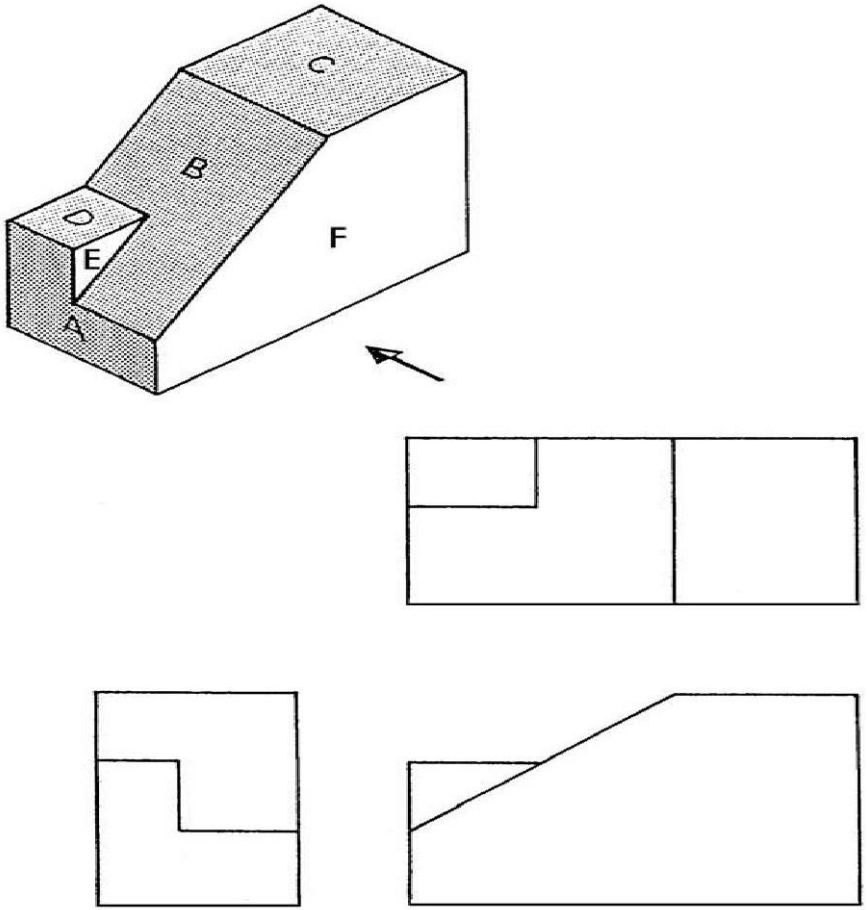

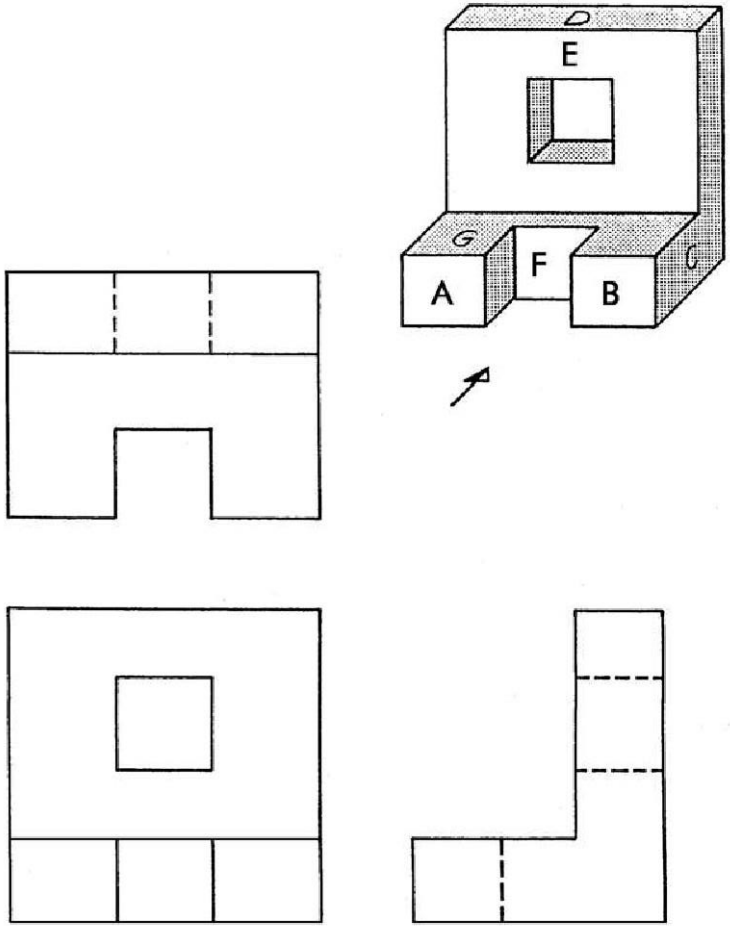

EXERCISES. Transfer the letters from the isometric drawing onto the same plane surfaces of the orthogonal drawing. Name each view.

DRG.	ORTHOGRAPHIC PROJECTION	EXERCISE 3

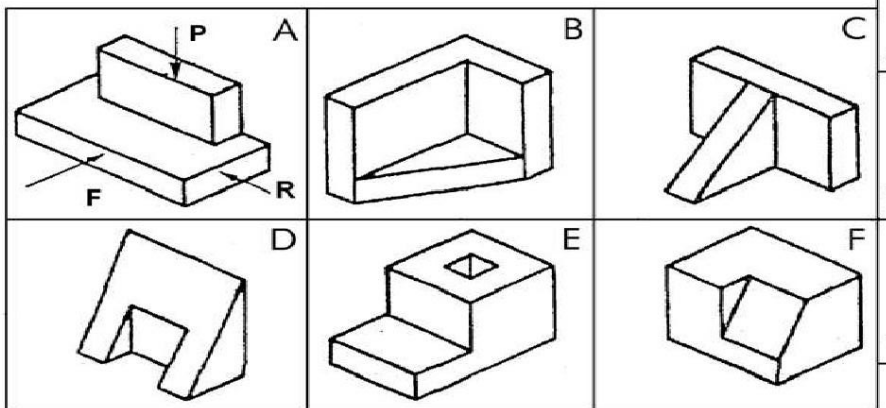

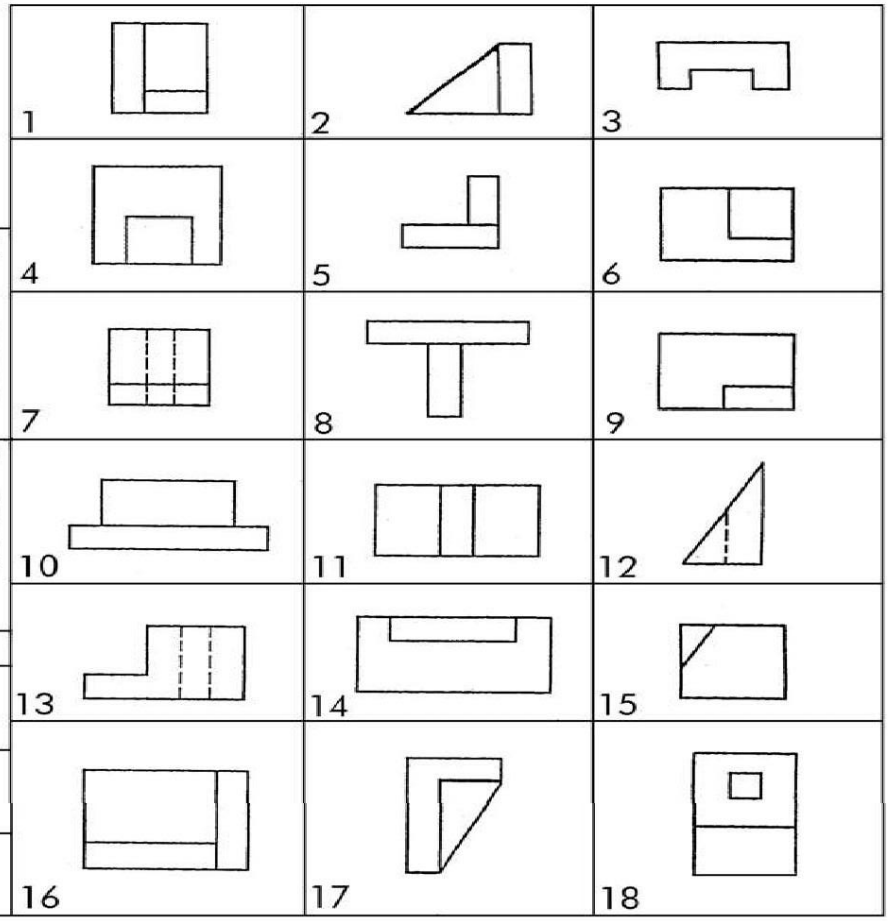

EXERCISES. From drawings 1 to 18 opposite select the view which is requested in the table below. Place the number of this view in the

appropriate position in the table.

DRAWING	A	B	C	D	E	F
FRONT view in direction of F	10					
PLAN view in direction of P						
SIDE view in direction of R						

DRG.	ORTHOGRAPHIC PROJECTION	EXERCISE 4

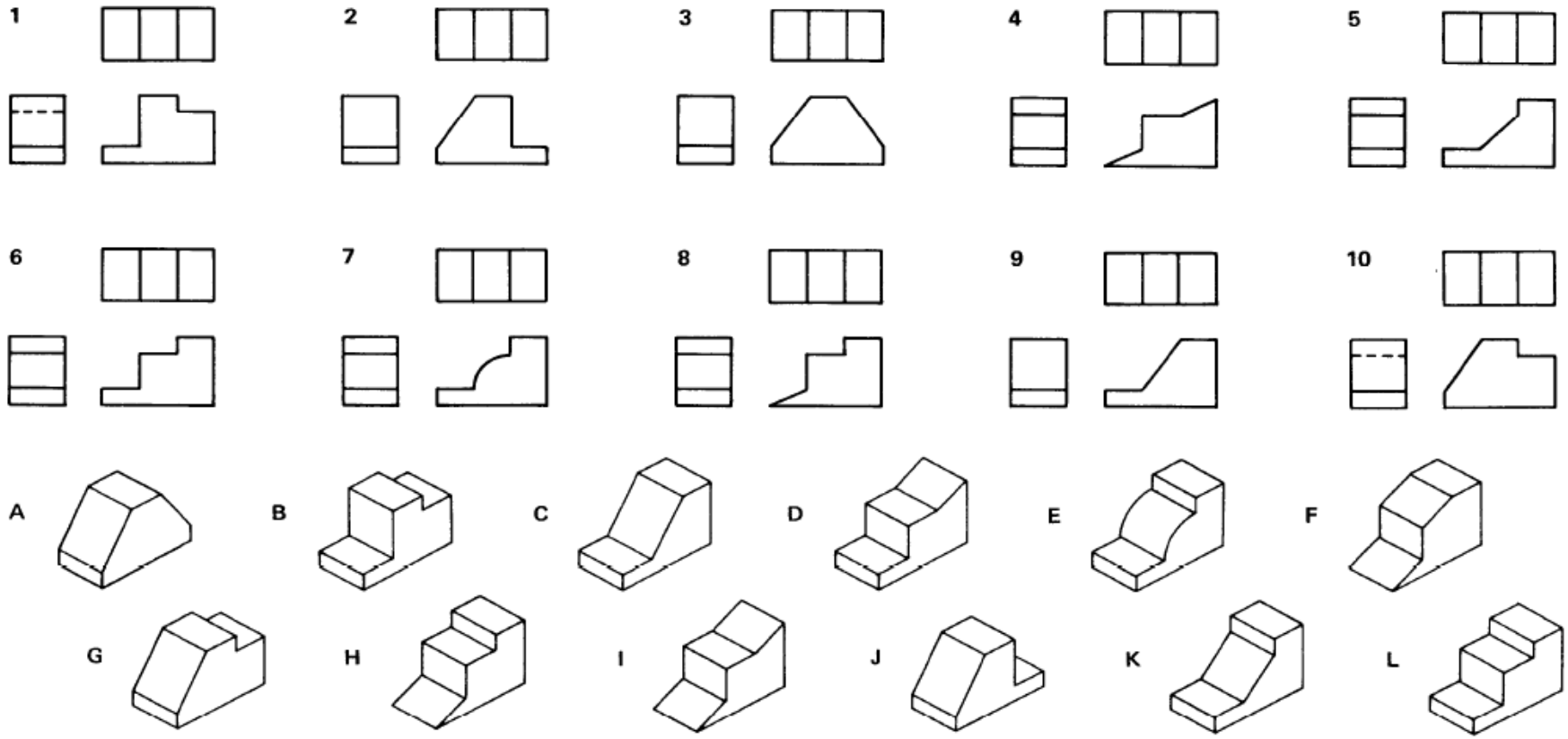

EXERCISES. Study the two types and complete the table by matching the numbered orthogonal drawings with the same isometric view.

1	2	3	4	5	6	7	8	9	10

DRG.	ORTHOGRAPHIC PROJECTION	EXERCISE 5

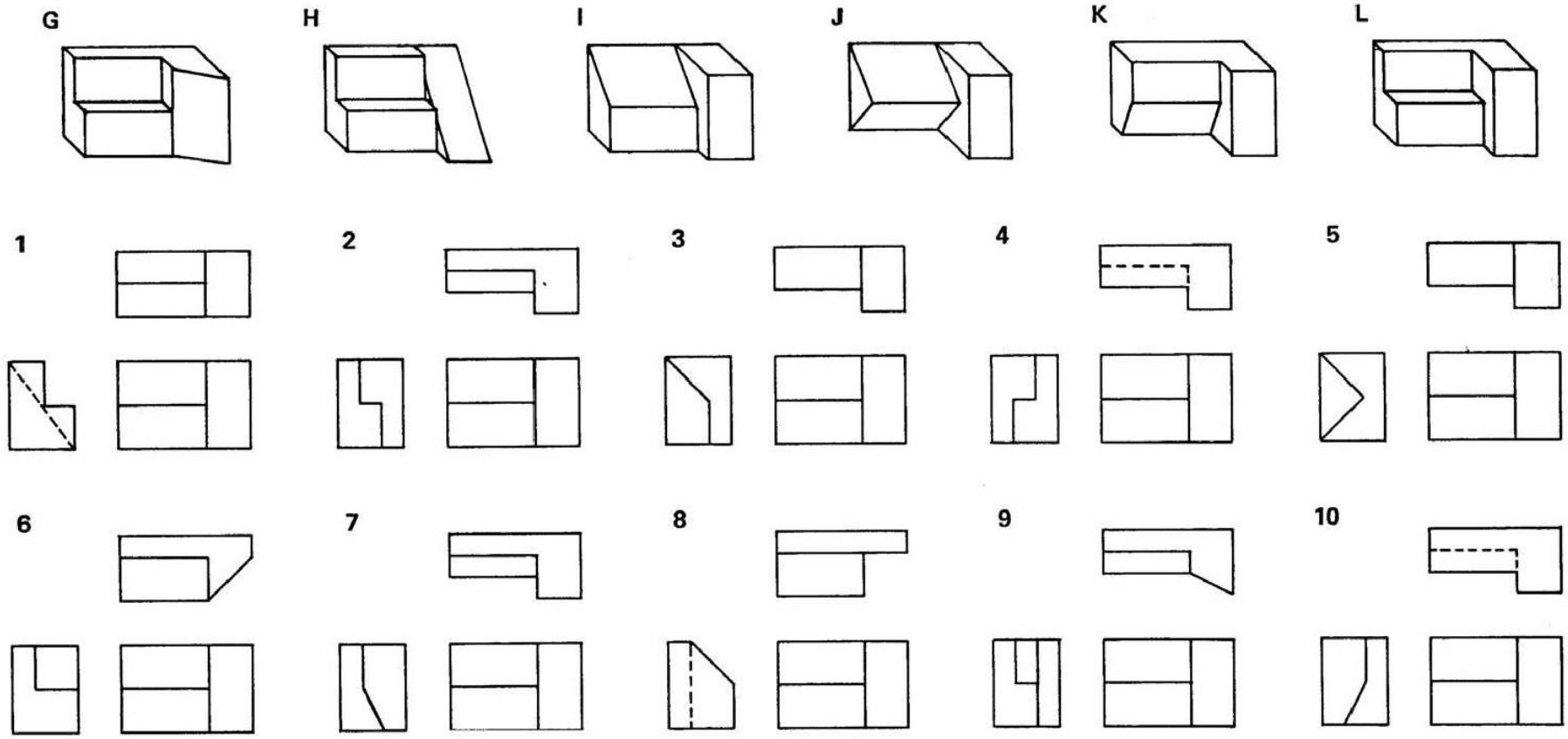

EXERCISES. Study the two types and complete the table by matching the numbered orthogonal drawings with the same oblique view.

A	B	C	D	E	F	G	H	I	J

DRG.	ORTHOGRAPHIC PROJECTION	EXERCISE 6

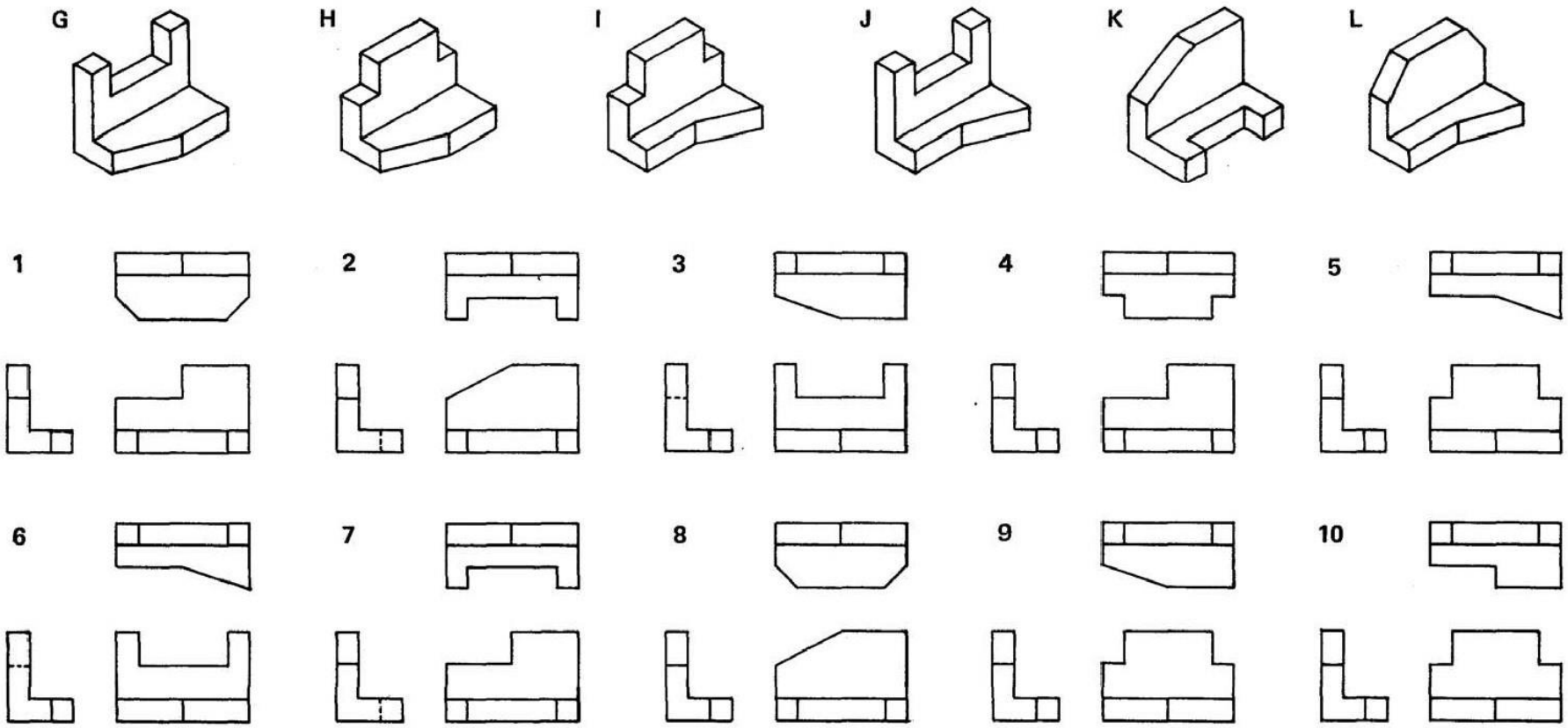

EXERCISES. Study the two types and complete the table by matching the numbered orthogonal drawings with the same isometric view.

A	B	C	D	E	F	G	H	I	J

DRG.	ORTHOGRAPHIC PROJECTION	EXERCISE 7

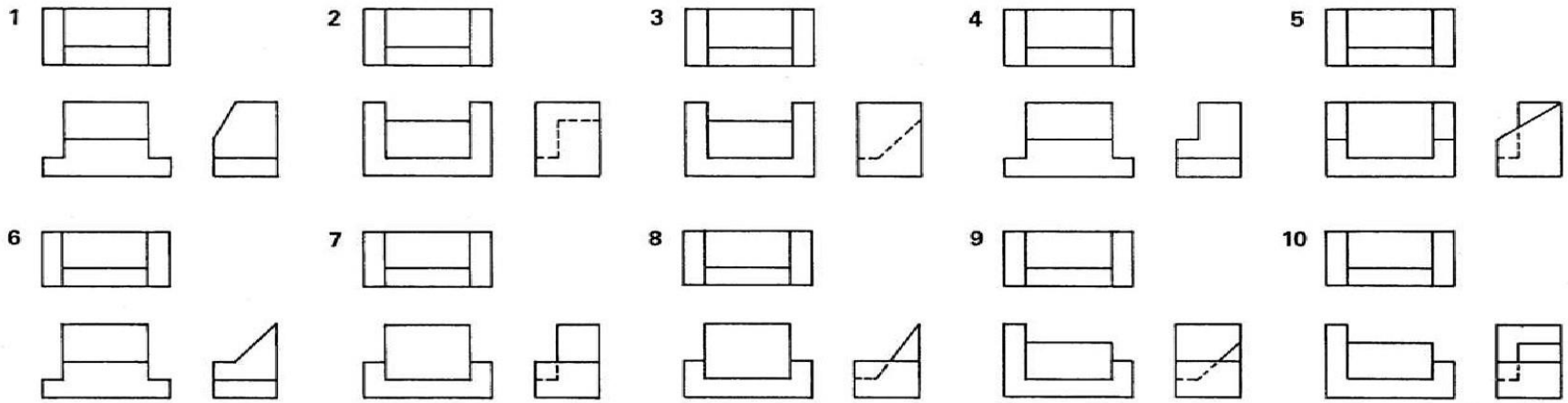

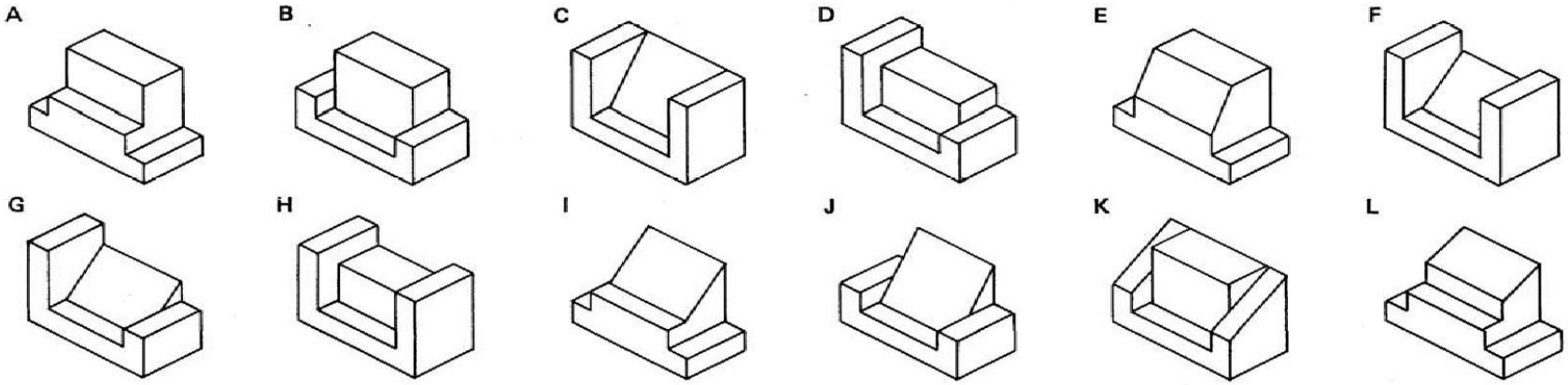

EXERCISES. Study the two types and complete the table by matching the numbered orthogonal drawings with the same isometric view.

1	2	3	4	5	6	7	8	9	10

DRG.	ORTHOGRAPHIC PROJECTION	EXERCISE 8

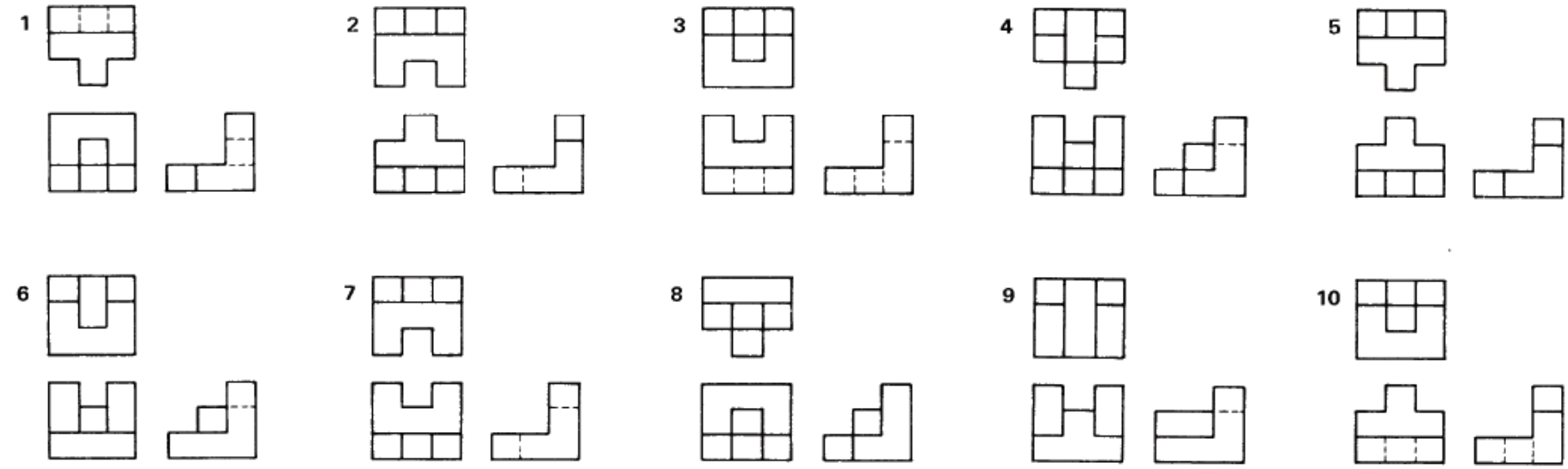

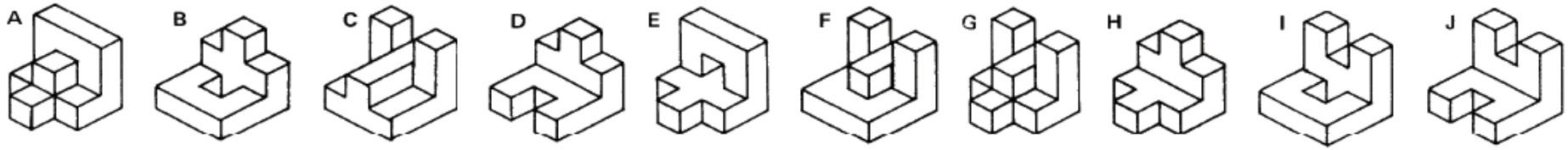

EXERCISES. Study the two types and complete the table by matching the numbered orthogonal drawings with the same isometric view.

1	2	3	4	5	6	7	8	9	10

DRG.	ORTHOGRAPHIC PROJECTION	EXERCISE 9

EXERCISES. **FREEHAND SKETCHING.**

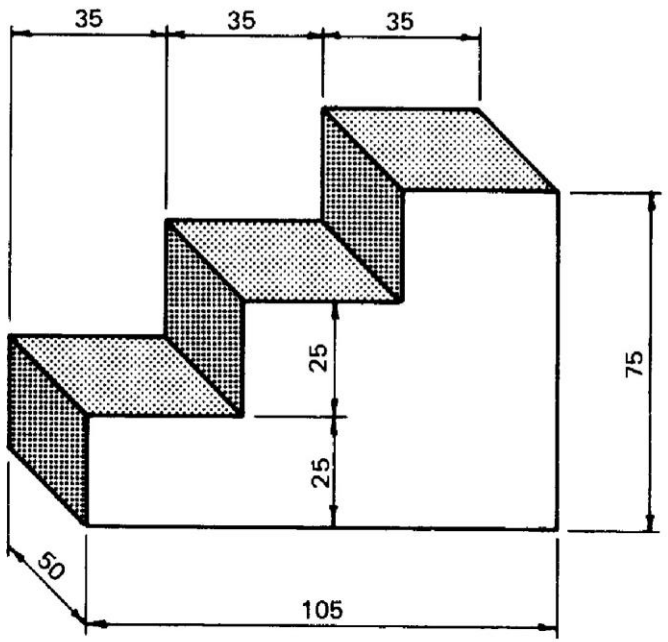

Sketch an orthographic projection of the component below

DRG.	ORTHOGRAPHIC PROJECTION	EXERCISE 10

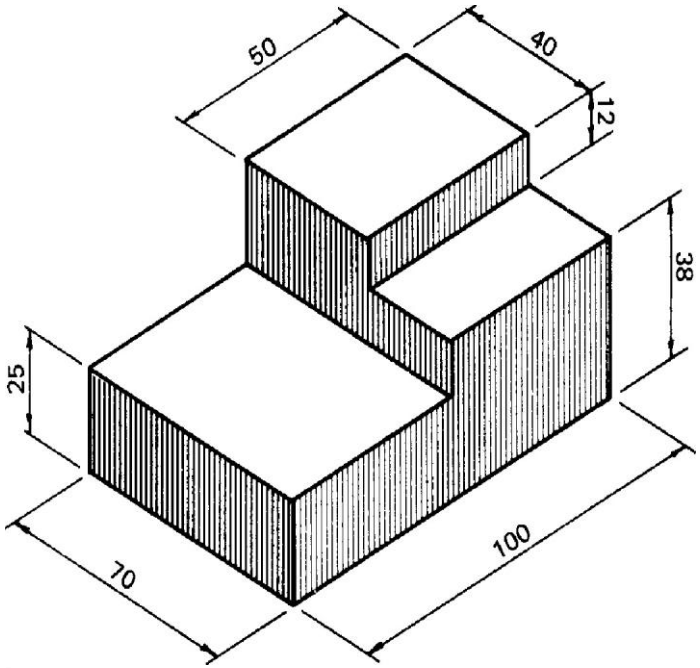

ERCISES. **FREEHAND SKETCHING.** Sketch an orthographic projection of the component below

38

ORTHOGRAPHIC PROJECTI 6